CSEC MATHEMATICS
JANUARY 2013

SECTION I

Answer ALL questions.

All working must be clearly shown.

1. (a) Using a calculator or otherwise, calculate the exact value of

$$(2.67 \times 4.1) - 1.3^2.$$ **(3 marks)**

(b) Mr Harry who lives in St Kitts is planning to travel to Barbados. A travel club offers the rates shown below.

Petty's Travel Club	
Holiday in Barbados	
Return Air Fare	US $356.00
Hotel Accommodation	US $97.00 per night

(i) Calculate the TOTAL cost of airfare and hotel accommodation for 3 nights using the rates offered by Petty's Travel Club. **(3 marks)**

(ii) Another travel club advertises the following package deal.

Angie's Travel Club
Holiday in Barbados
3 Nights Hotel Accommodation plus Return Air Fare
EC $1610.00

Calculate, in US dollars, the cost of the trip for 3 nights as advertised by Angie's travel club.

US $1.00 = EC $2.70 **(2 marks)**

(iii) State, giving a reason for your answer, which travel club (Petty's or Angie's) has the better offer. **(1 mark)**

(iv) The EC $1610.00 charged by Angie's Travel Club includes a sales tax of 15%. Calculate the cost of the trip for three nights BEFORE the sales tax was added. **(2 marks)**

Total 11 marks

2. (a) Solve for p

$$2(p + 5) - 7 = 4p.$$ **(2 marks)**

(b) Factorize completely

(i) $25m^2 - 1$ **(2 marks)**

(ii) $2n^2 - 3n - 20$ **(2 marks)**

(c) A candy store packages lollipops and toffees in bags for sale.

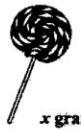

x grams

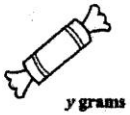

y grams

5 lollipops and 12 toffees have a mass of 61 grams.
10 lollipops and 13 toffees have a mass of 89 grams.

(i) If the mass of one lollipop is x grams and the mass of one toffee is y grams, write two equations in x and y to represent the above information. **(2 marks)**

(ii) Calculate the mass of

a) ONE lollipop

b) ONE toffee **(4 marks)**

Total 12 marks

3.

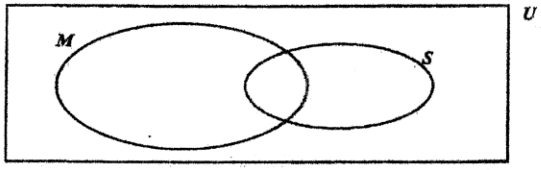

(a) There are 50 students in a class. Students in the class were given awards for Mathematics or Science.

36 students received awards in either Mathematics or Science.
6 students received awards in BOTH Mathematics and Science.
$2x$ students received awards for Mathematics only.
x students received awards for Science only.

In the Venn Diagram below:

U = {all the students in the class}
M = {students who received awards for Mathematics}
S = {students who received awards for Science}

(i) Copy and complete the Venn Diagram to represent the information about the awards given, showing the number of students in EACH subset. **(4 marks)**

(ii) Calculate the value of x. **(2 marks)**

(b)

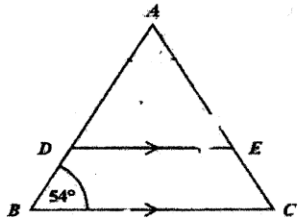

In the diagram below, **not drawn to scale**, ABC is an isosceles triangle with $AB = AC$ and angle $ABC = 54°$. DE is parallel to BC.

(i) Calculate, **giving a reason for your answer**, the measure of:

a) $\angle BAC$

b) $\angle AED$ **(4 marks)**

(ii) Explain why triangles ABC and ADE are similar but not congruent. **(2 marks)**

Total 12 marks

4. (a) Make r the subject of EACH of the following formulae:

(i) $r - h = rh$ **(2 marks)**

(ii) $V = \pi r^2 h$ **(2 marks)**

(b) The functions f and g are defined as follows:

$$f(x) = 2x + 5$$

$$g(x) = \frac{x-3}{2}$$

Evaluate:

(i) $f^{-1}(19)$ **(2 marks)**

(ii) $gf(3)$ **(2 marks)**

(c) A line segment GH has equation $3x + 2y = 15$.

(i) Determine the gradient of GH. **(1 mark)**

(ii) Another line segment, JK, is perpendicular to GH and passes through the point $(4, 1)$. Determine the equation of the line JK. **(3 marks)**

Total 12 marks

5. **An answer sheet is provided for this question.**

(a)

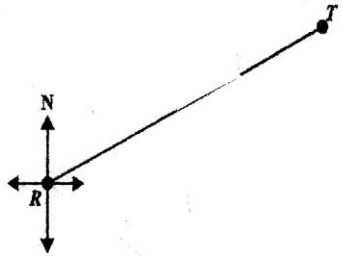

The diagram below is a scale drawing showing the line RT and the north direction on a playground.

It is drawn to a scale of **1 centimetre : 30 metres.**

Using the answer sheet provided.

(i) measure and state, in centimetres, the length of RT as drawn on the diagram. **(1 mark)**

(ii) measure and state, in degrees, the size of the angle that shows the bearing of T from R. **(2 marks)**

(iii) calculate the actual distance, in metres, on the playground that RT represents. **(2 marks)**

(b) A point M on the playground is located 300 metres from R on a bearing of 120°.

On the same answer sheet,

(i) calculate, in centimetres, the length of RM that should be used on the scale drawing. **(2 marks)**

(ii) using a ruler and a pair of compasses, draw the line RM on the scale drawing. **(4 marks)**

(iii) mark and name the angle in the scale drawing that measures 120°. **(1 mark)**

Total 12 marks

6.

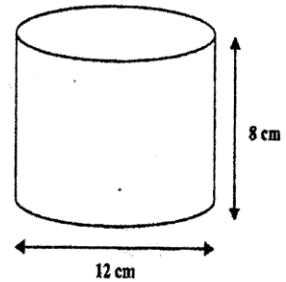

The diagram below, **not drawn to scale**, shows a hollow cylinder with height 8 cm and diameter 12 cm.

Use $\pi = 3.14$

(a) Calculate for the cylinder:

(i) The radius **(1 mark)**

(ii) The circumference of the cross section **(2 marks)**

(b)

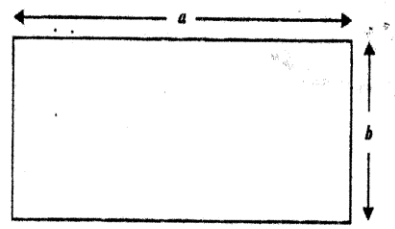

The rectangle shown below, **not drawn to scale**, represents the net of the curved surface of the cylinder shown above.

(i) State the values of a and b. **(2 marks)**

(ii) Hence, calculate the area of the curved surface of the cylinder. **(2 marks)**

(c) If 0.5 litres of water is poured into the cylinder, calculate, correct to one decimal place, the height of water in the cylinder. **(4 marks)**

Total 11 marks

7. The scores obtained by 100 children in a competition are summarized in the table below.

Score	Class mid-point (x)	Frequency (f)	$f \times x$
0–9	4.5	8	36
10–19	14.5	13	188.5
20–29		25	
30–39		22	
40–49		20	
50–59		12	
Total		**100**	

(a) (i) State the modal class interval. **(1 mark)**

(ii) State the class interval in which a score of 19.4 would lie. **(1 mark)**

(b) (i) Copy and complete the table to show

a) the class mid-points

b) the values of "$f \times x$" **(2 marks)**

(ii) Calculate the mean score for the sample. **(3 marks)**

(c) Explain why the value of the mean obtained in (b) (ii) is only an estimate of the true value. **(1 mark)**

(d) In order to qualify for the next round of the competition a student must score AT LEAST 40 points.

What is the probability that a student selected at random qualifies for the next round? **(2 marks)**

Total 10 marks

8.

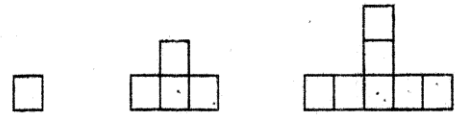

The first three diagrams in a sequence are shown below.

$n = 1$ $n = 2$ $n = 3$

(a) In your answer booklet, draw the FOURTH diagram in the sequence. **(2 marks)**

(b) The table below shows the number of squares in EACH diagram.

	Diagram (n)	Number of Squares
	1	1
	2	4
	3	7
(i)	4	a
(ii)	10	b
(iii)	c	40

Determine the values of

(i) a

(ii) b

(iii) c **(5 marks)**

(c) Write down, in terms of n, the number of squares in the nth diagram of the sequence. **(3 marks)**

Total 10 marks

9. (a) The table below shows corresponding values of x and y for the function

$$y = \frac{3}{x}, \quad x \neq 0$$

where y represents the velocity of a particle after x seconds.

x (sec)	0.25	0.5	1	2	3	4	5	6
y (m/s)	12		3	1.5		0.75		0.5

(i) Copy and complete the table for the function. **(2 marks)**

(ii) Using a scale of **2 cm to represent 1 unit on the x axis and 1 cm to represent 1 unit on the y axis**, plot the points from your table, drawing a smooth curve through all points. **(5 marks)**

(b) (i) Write $f(x) = 3x^2 - 5x + 1$ in the form $a(x - h)^2 + k$ where a, h and k are constants to be determined. **(2 marks)**

(ii) Hence, or otherwise, determine the minimum value of $f(x)$ and the value of x for which $f(x)$ is a minimum. **(2 marks)**

(iii) Solve the equation

$3x^2 - 5x + 1 = 0$ expressing your answer correct to two decimal places. **(4 marks)**

Total 15 marks

GEOMETRY AND TRIGONOMETRY

10.

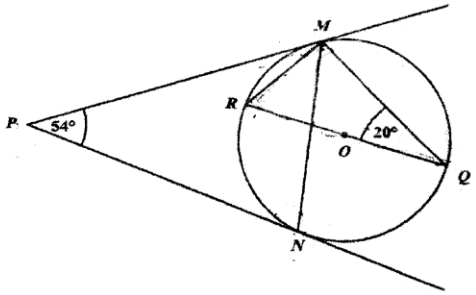

(a) The diagram below, **not drawn to scale**, shows a circle, centre O. RQ is a diameter and PM and PN are tangents to the circle. Angle $MPN = 54°$ and angle $RQM = 20°$.

Calculate, giving reasons for your answer, the measure of:

(i) $\angle MRQ$ **(2 marks)**

(ii) $\angle PMR$ **(2 marks)**

(iii) $\angle PMN$ **(3 marks)**

(b)

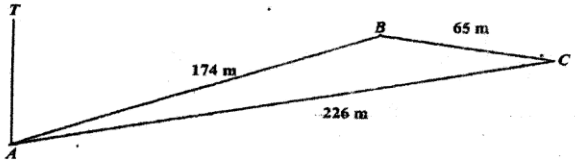

(i) The diagram below, **not drawn to scale**, shows the position of three points A, B and C on a horizontal plane.

$AB = 174$ metres, $BC = 65$ metres and $AC = 226$ metres

Calculate

a) the measure of angle ABC **(2 marks)**

b) the area of triangle ABC. **(2 marks)**

(ii) The line TA represents a vertical lighthouse. The angle of elevation of T from B is 23°.

a) In your answer booklet, draw the triangle TAB showing the angle of elevation. **(2 marks)**

b) Calculate the height, TA, of the lighthouse. **(2 marks)**

Total 15 marks

VECTORS AND MATRICES

11.

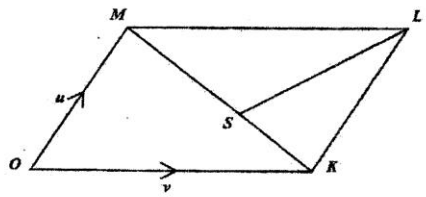

(a) The diagram below, **not drawn to scale**, shows a parallelogram $OKLM$ where O is the origin. The point S is on KM such that $MS = 2\ SK$. $\overrightarrow{OK} = v$ and $\overrightarrow{OM} = u$.

Express EACH of the following in terms of u and v:

(i) $\overrightarrow{MK}$ **(1 mark)**

(ii) $\overrightarrow{SL}$ **(2 marks)**

(iii) $\overrightarrow{OS}$ **(2 marks)**

(b) The matrix $J = \begin{pmatrix} 0 & -1 \\ 1 & 0 \end{pmatrix}$ represents a single transformation.

The image of the point P under transformation J is (5, 4).

Determine the coordinates of P. **(3 marks)**

(c) (i) Write down a matrix, H, of size 2 x 2 which represents an enlargement of scale factor 3 about the origin. **(1 mark)**

(ii) Determine the coordinates of the point (5, –7) under the combined transformation, H followed by J. **(2 marks)**

A superstore sells 3 models of cell phones. Model A costs $40, model B costs $55 and model C costs $120 each.

The weekly sales for 2 weeks in June were:

Week 1	**Week 2**
2 model A	no model A
5 model B	6 model B
3 model C	10 model C

(i) Write down a matrix of size 3 x 2 which represents the sales for the two weeks. **(1 mark)**

(ii) Write down a matrix of size 1 x 3 which represents the cost of the different models of cell phones. **(1 mark)**

(iii) Write down the multiplication of the two matrices which represents the superstore's takings from the sale of cell phones for each of the two weeks. **(2 marks)**

Total 15 marks

END OF TEST